eVidyarthi
FREE Education

JEE-2007
Paper 2

1. In the experiment to determine the speed of sound using a resonance column,
   (A) prongs of the tuning fork are kept in a vertical plane
   (B) prongs of the tuning fork are kept in a horizontal plane
   (C) in one of the two resonances observed, the length of the resonating air column is close to the wavelength of sound in air
   (D) in one of the two resonances observed, the length of the resonating air column is close to half of the wavelength of sound in air

Answer ● ○ ○ ○
(A) (B) (C) (D)

2. A student performs an experiment to determine the Young's modulus of a wire, exactly 2 m long, by Searle's method. In a particular reading, the student measures the extension in the length of the wire to be 0.8 mm with an uncertainty of ± 0.05 mm at a load of exactly 1.0 kg. The student also measures the diameter of the wire to be 0.4 mm with an uncertainty of ± 0.01 mm. Take $g = 9.8\ \text{m/s}^2$ (exact). The Young's modulus obtained from the reading is
   (A) $(2.0 \pm 0.3) \times 10^{11}\ \text{N/m}^2$
   (B) $(2.0 \pm 0.2) \times 10^{11}\ \text{N/m}^2$
   (C) $(2.0 \pm 0.1) \times 10^{11}\ \text{N/m}^2$
   (D) $(2.0 \pm 0.05) \times 10^{11}\ \text{N/m}^2$

Answer ● ○ ○ ○
(A) (B) (C) (D)

OR

○ ● ○ ○
(A) (B) (C) (D)

3. A particle moves in the X-Y plane under the influence of a force such that its linear momentum is $\vec{p}(t) = A\left[\hat{i}\cos(kt) - \hat{j}\sin(kt)\right]$, where A and k are constants. The angle between the force and the momentum is
   (A) 0°
   (B) 30°
   (C) 45°
   (D) 90°

Answer ○ ○ ○ ●
(A) (B) (C) (D)

Educational Material Downloaded from http://www.evidyarthi.in/
Get CBSE Notes, Video Tutorials, Test Papers & Sample Papers

eVidyarthi

4.

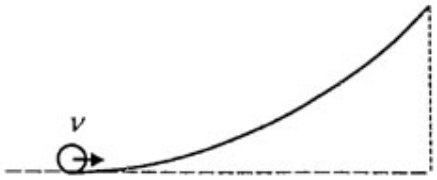

A small object of uniform density rolls up a curved surface with an initial velocity v. It reaches up to a maximum height of $\frac{3v^2}{4g}$ with respect to the initial position. The object is

(A) ring (B) solid sphere (C) hollow sphere (D) disc

Answer ○ ○ ○ ●

(A) (B) (C) (D)

5.

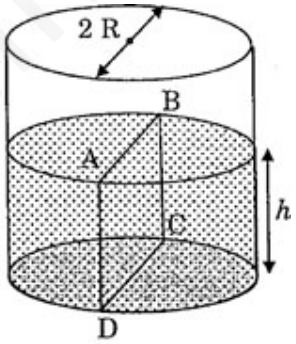

Water is filled up to a height h in a beaker of radius R as shown in the figure. The density of water is ρ, the surface tension of water is T and the atmospheric pressure is P_0. Consider a vertical section ABCD of the water column through a diameter of the beaker. The force on water on one side of this section by water on the other side of this section has magnitude

(A) $\left|2P_0Rh+\pi R^2\rho gh-2RT\right|$ (B) $\left|2P_0Rh+R\rho gh^2-2RT\right|$

(C) $\left|P_0\pi R^2+R\rho gh^2-2RT\right|$ (D) $\left|P_0\pi R^2+R\rho gh^2+2RT\right|$

Answer ○ ● ○ ○

(A) (B) (C) (D)

Educational Material Downloaded from http://www.evidyarthi.in/
Get CBSE Notes, Video Tutorials, Test Papers & Sample Papers

eVidyarthi

6.

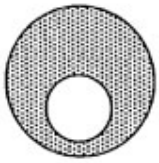

A spherical portion has been removed from a solid sphere having a charge distributed uniformly in its volume as shown in the figure. The electric field inside the emptied space is

(A) zero everywhere
(B) non-zero and uniform
(C) non-uniform
(D) zero only at its center

Answer ○ (A) ● (B) ○ (C) ○ (D)

7. Positive and negative point charges of equal magnitude are kept at $\left(0, 0, \frac{a}{2}\right)$ and $\left(0, 0, \frac{-a}{2}\right)$, respectively. The work done by the electric field when another positive point charge is moved from $(-a, 0, 0)$ to $(0, a, 0)$ is

(A) positive
(B) negative
(C) zero
(D) depends on the path connecting the initial and final positions

Answer ○ (A) ○ (B) ● (C) ○ (D)

Educational Material Downloaded from http://www.evidyarthi.in/
Get CBSE Notes, Video Tutorials, Test Papers & Sample Papers

eVidyarthi
FREE Education

8. A magnetic field $\vec{B} = B_0\hat{j}$ exists in the region $a < x < 2a$ and $\vec{B} = -B_0\hat{j}$, in the region $2a < x < 3a$, where B_0 is a positive constant. A positive point charge moving with a velocity $\vec{v} = v_0\hat{i}$, where v_0 is a positive constant, enters the magnetic field at $x = a$. The trajectory of the charge in this region can be like,

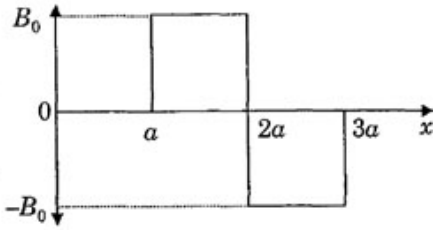

(A)
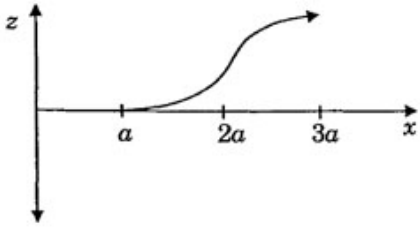

(B)
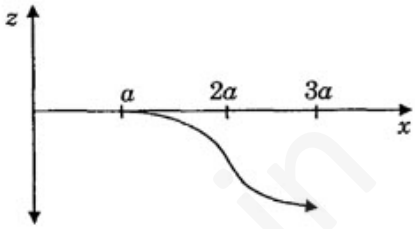

(C)
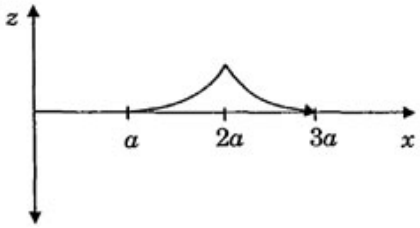

(D)
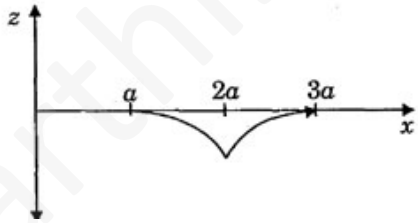

Answer ● (A) ○ (B) ○ (C) ○ (D)

9. Electrons with de-Broglie wavelength λ fall on the target in an X-ray tube. The cut-off wavelength of the emitted X-rays is

(A) $\lambda_0 = \dfrac{2mc\lambda^2}{h}$

(B) $\lambda_0 = \dfrac{2h}{mc}$

(C) $\lambda_0 = \dfrac{2m^2c^2\lambda^3}{h^2}$

(D) $\lambda_0 = \lambda$

Answer ● (A) ○ (B) ○ (C) ○ (D)

Educational Material Downloaded from http://www.evidyarthi.in/
Get CBSE Notes, Video Tutorials, Test Papers & Sample Papers

eVidyarthi

10. STATEMENT-1

If there is no external torque on a body about its center of mass, then the velocity of the center of mass remains constant.

because

STATEMENT-2

The linear momentum of an isolated system remains constant.

(A) Statement-1 is True, Statement-2 is True; Statement-2 **is** a correct explanation for Statement-1

(B) Statement-1 is True, Statement-2 is True; Statement-2 **is NOT** a correct explanation for Statement-1

(C) Statement-1 is True, Statement-2 is False

(D) Statement-1 is False, Statement-2 is True

Answer ○ (A) ○ (B) ○ (C) ● (D)

11. STATEMENT-1

A cloth covers a table. Some dishes are kept on it. The cloth can be pulled out without dislodging the dishes from the table.

because

STATEMENT-2

For every action there is an equal and opposite reaction.

(A) Statement-1 is True, Statement-2 is True; Statement-2 **is** a correct explanation for Statement-1

(B) Statement-1 is True, Statement-2 is True; Statement-2 **is NOT** a correct explanation for Statement-1

(C) Statement-1 is True, Statement-2 is False

(D) Statement-1 is False, Statement-2 is True

Answer ○ (A) ● (B) ○ (C) ○ (D)

Educational Material Downloaded from http://www.evidyarthi.in/
Get CBSE Notes, Video Tutorials, Test Papers & Sample Papers

eVidyarthi

12.

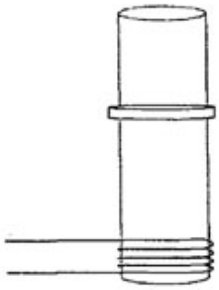

STATEMENT-1

A vertical iron rod has a coil of wire wound over it at the bottom end. An alternating current flows in the coil. The rod goes through a conducting ring as shown in the figure. The ring can float at a certain height above the coil.

because

STATEMENT-2

In the above situation, a current is induced in the ring which interacts with the horizontal component of the magnetic field to produce an average force in the upward direction.

(A) Statement-1 is True, Statement-2 is True; Statement-2 **is** a correct explanation for Statement-1

(B) Statement-1 is True, Statement-2 is True; Statement-2 **is NOT** a correct explanation for Statement-1

(C) Statement-1 is True, Statement-2 is False

(D) Statement-1 is False, Statement-2 is True

Answer ● (A) ○ (B) ○ (C) ○ (D)

13. STATEMENT-1

The total translational kinetic energy of all the molecules of a given mass of an ideal gas is 1.5 times the product of its pressure and its volume.

because

STATEMENT-2

The molecules of a gas collide with each other and the velocities of the molecules change due to the collision.

(A) Statement-1 is True, Statement-2 is True; Statement-2 **is** a correct explanation for Statement-1

(B) Statement-1 is True, Statement-2 is True; Statement-2 **is NOT** a correct explanation for Statement-1

(C) Statement-1 is True, Statement-2 is False

(D) Statement-1 is False, Statement-2 is True

Answer ○ (A) ● (B) ○ (C) ○ (D)

Educational Material Downloaded from http://www.evidyarthi.in/
Get CBSE Notes, Video Tutorials, Test Papers & Sample Papers

eVidyarthi
FREE Education

14. The speed of sound of the whistle is

(A) 340 m/s for passengers in A and 310 m/s for passengers in B
(B) 360 m/s for passengers in A and 310 m/s for passengers in B
(C) 310 m/s for passengers in A and 360 m/s for passengers in B
(D) 340 m/s for passengers in both the trains

Answer ○ ● ○ ○
(A) (B) (C) (D)

15. The distribution of the sound intensity of the whistle as observed by the passengers in train A is best represented by

(A)
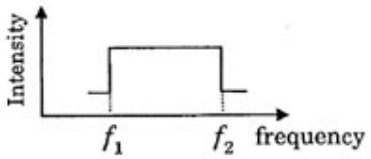

(B)
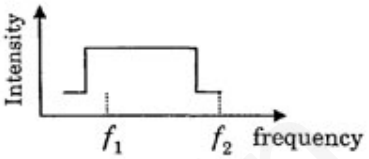

(C)
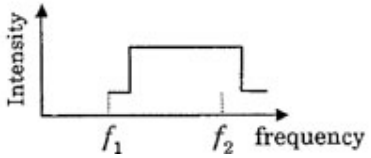

(D)
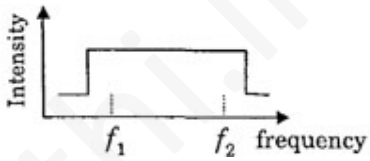

Answer ● ○ ○ ○
(A) (B) (C) (D)

16. The spread of frequency as observed by the passengers in train B is

(A) 310 Hz (B) 330 Hz (C) 350 Hz (D) 290 Hz

Answer ● ○ ○ ○
(A) (B) (C) (D)

17. Light travels as a

(A) parallel beam in each medium
(B) convergent beam in each medium
(C) divergent beam in each medium
(D) divergent beam in one medium and convergent beam in the other medium

Answer ● ○ ○ ○
(A) (B) (C) (D)

Educational Material Downloaded from http://www.evidyarthi.in/
Get CBSE Notes, Video Tutorials, Test Papers & Sample Papers

eVidyarthi

18. The phases of the light wave at c, d, e and f are ϕ_c, ϕ_d, ϕ_e and ϕ_f respectively. It is given that $\phi_c \neq \phi_f$.

(A) ϕ_c cannot be equal to ϕ_d

(B) ϕ_d can be equal to ϕ_e

(C) $(\phi_d - \phi_f)$ is equal to $(\phi_c - \phi_e)$

(D) $(\phi_d - \phi_c)$ is not equal to $(\phi_f - \phi_e)$

Answer ○ (A) ○ (B) ● (C) ○ (D)

19. Speed of light is

(A) the same in medium-1 and medium-2

(B) larger in medium-1 than in medium-2

(C) larger in medium-2 than in medium-1

(D) different at b and d

Answer ○ (A) ● (B) ○ (C) ○ (D)

evidyarthi.in

Educational Material Downloaded from http://www.evidyarthi.in/
Get CBSE Notes, Video Tutorials, Test Papers & Sample Papers

eVidyarthi

20. **Column I** describes some situations in which a small object moves. **Column II** describes some characteristics of these motions. Match the situations in **Column I** with the characteristics in **Column II** and indicate your answer by darkening appropriate bubbles in the 4×4 matrix given in the ORS.

Column I	**Column II**
(A) The object moves on the x-axis under a conservative force in such a way that its "speed" and "position" satisfy $v = c_1\sqrt{c_2 - x^2}$, where c_1 and c_2 are positive constants.	(p) The object executes a simple harmonic motion.
(B) The object moves on the x-axis in such a way that its velocity and its displacement from the origin satisfy $v = -kx$, where k is a positive constant.	(q) The object does not change its direction.
(C) The object is attached to one end of a mass-less spring of a given spring constant. The other end of the spring is attached to the ceiling of an elevator. Initially everything is at rest. The elevator starts going upwards with a constant acceleration a. The motion of the object is observed from the elevator during the period it maintains this acceleration.	(r) The kinetic energy of the object keeps on decreasing.
(D) The object is projected from the earth's surface vertically upwards with a speed $2\sqrt{GM_e / R_e}$, where, M_e is the mass of the earth and R_e is the radius of the earth. Neglect forces from objects other than the earth.	(s) The object can change its direction only once.

Answer

	p	q	r	s
A	●	○	○	○
B	○	●	●	○
C	●	○	○	○
D	○	●	●	○

OR

	p	q	r	s
A	●	○	○	○
B	○	●	●	○
C	●	○	○	○
D	○	○	●	○

Educational Material Downloaded from http://www.evidyarthi.in/
Get CBSE Notes, Video Tutorials, Test Papers & Sample Papers

eVidyarthi

21. Two wires each carrying a steady current I are shown in four configurations in **Column I**. Some of the resulting effects are described in **Column II**. Match the statements in **Column I** with the statements in **Column II** and indicate your answer by darkening appropriate bubbles in the 4×4 matrix given in the ORS.

Column I		Column II
(A) Point P is situated midway between the wires.	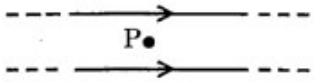	(p) The magnetic fields (B) at P due to the currents in the wires are in the same direction.
(B) Point P is situated at the mid-point of the line joining the centers of the circular wires, which have same radii.	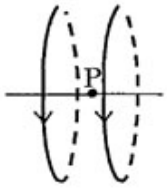	(q) The magnetic fields (B) at P due to the currents in the wires are in opposite directions.
(C) Point P is situated at the mid-point of the line joining the centers of the circular wires, which have same radii.	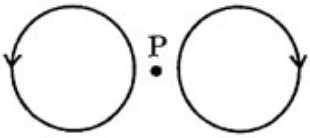	(r) There is no magnetic field at P.
(D) Point P is situated at the common center of the wires.	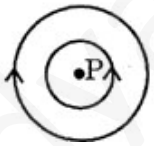	(s) The wires repel each other.

Answer

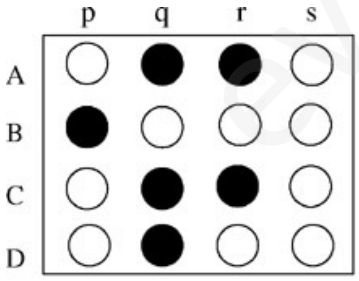

OR

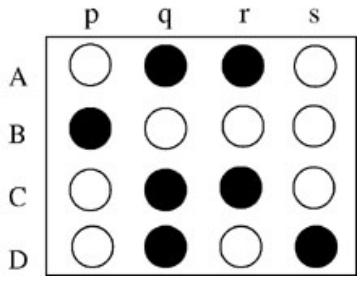

Educational Material Downloaded from http://www.evidyarthi.in/
Get CBSE Notes, Video Tutorials, Test Papers & Sample Papers

eVidyarthi
FREE Education

22. **Column I** gives some devices and **Column II** gives some processes on which the functioning of these devices depend. Match the devices in **Column I** with the processes in **Column II** and indicate your answer by darkening appropriate bubbles in the 4×4 matrix given in the ORS.

Column I	**Column II**
(A) Bimetallic strip	(p) Radiation from a hot body
(B) Steam engine	(q) Energy conversion
(C) Incandescent lamp	(r) Melting
(D) Electric fuse	(s) Thermal expansion of solids

Answer **A – 's, q'** **OR** **'s' alone**

B – 'q'

C – 'p, q' **OR** **'p' alone**

D – 'q, r' **OR** **'r' alone**

23. Consider a titration of potassium dichromate solution with acidified Mohr's salt solution using diphenylamine as indicator. The number of moles of Mohr's salt required per mole of dichromate is

(A) 3 (B) 4 (C) 5 (D) 6

Answer ○ ○ ○ ●

(A) (B) (C) (D)

24. Among the following metal carbonyls, the C–O bond order is lowest in

(A) $[Mn(CO)_6]^+$ (B) $[Fe(CO)_5]$ (C) $[Cr(CO)_6]$ (D) $[V(CO)_6]^-$

Answer ○ ○ ○ ●

(A) (B) (C) (D)

25. A solution of a metal ion when treated with KI gives a red precipitate which dissolves in excess KI to give a colourless solution. Moreover, the solution of metal ion on treatment with a solution of cobalt(II) thiocyanate gives rise to a deep blue crystalline precipitate. The metal ion is

(A) Pb^{2+} (B) Hg^{2+} (C) Cu^{2+} (D) Co^{2+}

Answer ○ ● ○ ○

(A) (B) (C) (D)

Educational Material Downloaded from http://www.evidyarthi.in/
Get CBSE Notes, Video Tutorials, Test Papers & Sample Papers

eVidyarthi

26. Cyclohexene on ozonolysis followed by reaction with zinc dust and water gives compound **E**. Compound **E** on further treatment with aqueous KOH yields compound **F**. Compound **F** is

(A) 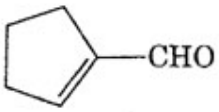

(B) 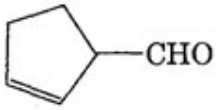

(C) 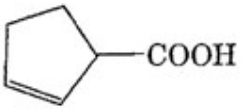

(D) 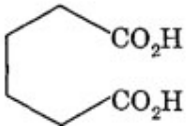

Answer ● ○ ○ ○

(A) (B) (C) (D)

27. The number of stereoisomers obtained by bromination of *trans*-2-butene is

(A) 1 (B) 2 (C) 3 (D) 4

Answer ● ○ ○ ○

(A) (B) (C) (D)

28. Among the following, the least stable resonance structure is

(A) 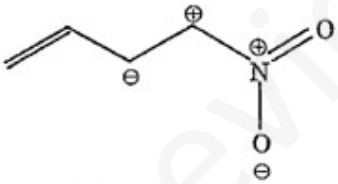

(B) 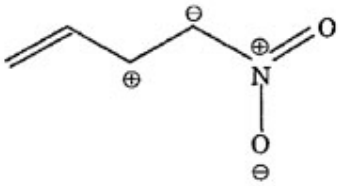

(C) 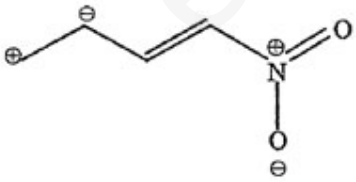

(D) 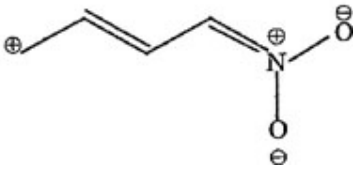

Answer ● ○ ○ ○

(A) (B) (C) (D)

Educational Material Downloaded from http://www.evidyarthi.in/
Get CBSE Notes, Video Tutorials, Test Papers & Sample Papers

eVidyarthi
FREE Education

29. A positron is emitted from $^{23}_{11}Na$. The ratio of the atomic mass and atomic number of the resulting nuclide is

(A) 22/10 (B) 22/11

(C) 23/10 (D) 23/12

Answer ○ ○ ● ○

(A) (B) (C) (D)

30. For the process $H_2O(l)$ (1 bar, 373 K) $\rightarrow$ $H_2O(g)$ (1 bar, 373 K), the correct set of thermodynamic parameters is

(A) $\Delta G = 0, \Delta S = +ve$ (B) $\Delta G = 0, \Delta S = -ve$

(C) $\Delta G = +ve, \Delta S = 0$ (D) $\Delta G = -ve, \Delta S = +ve$

Answer ● ○ ○ ○

(A) (B) (C) (D)

31. Consider a reaction aG + bH $\rightarrow$ Products. When concentration of both the reactants G and H is doubled, the rate increases by eight times. However, when concentration of G is doubled keeping the concentration of H fixed, the rate is doubled. The overall order of the reaction is

(A) 0 (B) 1 (C) 2 (D) 3

Answer ○ ○ ○ ●

(A) (B) (C) (D)

Educational Material Downloaded from http://www.evidyarthi.in/
Get CBSE Notes, Video Tutorials, Test Papers & Sample Papers

eVidyarthi
FREE Education

32. STATEMENT-1 : Alkali metals dissolve in liquid ammonia to give blue solutions.

because

STATEMENT-2 : Alkali metals in liquid ammonia give solvated species of the type $[M(NH_3)_n]^+$ (M = alkali metals).

(A) Statement-1 is True, Statement-2 is True; Statement-2 **is** a correct explanation for Statement-1

(B) Statement-1 is True; Statement-2 is True; Statement-2 **is NOT** a correct explanation for Statement-1

(C) Statement-1 is True, Statement-2 is False

(D) Statement-1 is False, Statement-2 is True

Answer ○ (A) ● (B) ○ (C) ○ (D)

33. STATEMENT-1 : Glucose gives a reddish-brown precipitate with Fehling's solution.

because

STATEMENT-2 : Reaction of glucose with Fehling's solution gives CuO and gluconic acid.

(A) Statement-1 is True, Statement-2 is True; Statement-2 **is** a correct explanation for Statement-1

(B) Statement-1 is True, Statement-2 is True; Statement-2 **is NOT** a correct explanation for Statement-1

(C) Statement-1 is True, Statement-2 is False

(D) Statement-1 is False, Statement-2 is True

Answer ○ (A) ○ (B) ● (C) ○ (D)

Educational Material Downloaded from http://www.evidyarthi.in/
Get CBSE Notes, Video Tutorials, Test Papers & Sample Papers

eVidyarthi

34. STATEMENT-1 : Molecules that are not superimposable on their mirror images are chiral.

because

STATEMENT-2 : All chiral molecules have chiral centres.

(A) Statement-1 is True, Statement-2 is True; Statement-2 **is** a correct explanation for Statement-1

(B) Statement-1 is True, Statement-2 is True; Statement-2 **is NOT** a correct explanation for Statement-1

(C) Statement-1 is True, Statement-2 is False

(D) Statement-1 is False, Statement-2 is True

Answer ○ (A) ○ (B) ● (C) ○ (D)

35. STATEMENT-1 : Band gap in germanium is small.

because

STATEMENT-2 : The energy spread of each germanium atomic energy level is infinitesimally small.

(A) Statement-1 is True, Statement-2 is True; Statement-2 **is** a correct explanation for Statement-1

(B) Statement-1 is True, Statement-2 is True; Statement-2 **is NOT** a correct explanation for Statement-1

(C) Statement-1 is True, Statement-2 is False

(D) Statement-1 is False, Statement-2 is True

Answer ○ (A) ● (B) ○ (C) ○ (D)

Educational Material Downloaded from http://www.evidyarthi.in/
Get CBSE Notes, Video Tutorials, Test Papers & Sample Papers

eVidyarthi

36. Among the following, identify the correct statement.

(A) Chloride ion is oxidised by O_2
(B) Fe^{2+} is oxidised by iodine
(C) Iodide ion is oxidised by chlorine
(D) Mn^{2+} is oxidised by chlorine

Answer ○ ○ ● ○
(A) (B) (C) (D)

37. While Fe^{3+} is stable, Mn^{3+} is not stable in acid solution because

(A) O_2 oxidises Mn^{2+} to Mn^{3+}
(B) O_2 oxidises both Mn^{2+} to Mn^{3+} and Fe^{2+} to Fe^{3+}
(C) Fe^{3+} oxidises H_2O to O_2
(D) Mn^{3+} oxidises H_2O to O_2

Answer ○ ○ ○ ●
(A) (B) (C) (D)

38. Sodium fusion extract, obtained from aniline, on treatment with iron(II) sulphate and H_2SO_4 in presence of air gives a Prussian blue precipitate. The blue colour is due to the formation of

(A) $Fe_4[Fe(CN)_6]_3$
(B) $Fe_3[Fe(CN)_6]_2$
(C) $Fe_4[Fe(CN)_6]_2$
(D) $Fe_3[Fe(CN)_6]_3$

Answer ● ○ ○ ○
(A) (B) (C) (D)

39. Which one of the following reagents is used in the above reaction?

(A) aq. NaOH + CH_3Cl
(B) aq. NaOH + CH_2Cl_2
(C) aq. NaOH + $CHCl_3$
(D) aq. NaOH + CCl_4

Answer ○ ○ ● ○
(A) (B) (C) (D)

Educational Material Downloaded from http://www.evidyarthi.in/
Get CBSE Notes, Video Tutorials, Test Papers & Sample Papers

eVidyarthi
FREE Education

40. The electrophile in this reaction is

(A) $:CHCl$ (B) $^{+}CHCl_2$ (C) $:CCl_2$ (D) $\cdot CCl_3$

Answer ○ ○ ● ○
(A) (B) (C) (D)

41. The structure of the intermediate **I** is

(A)
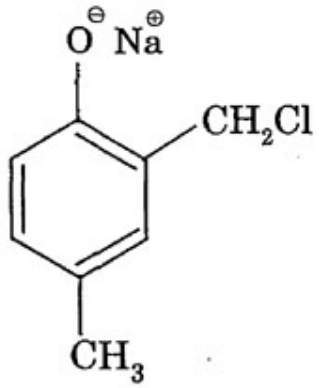

(B)
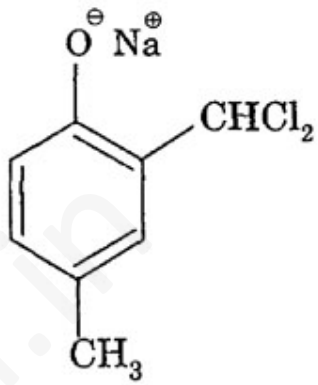

(C)
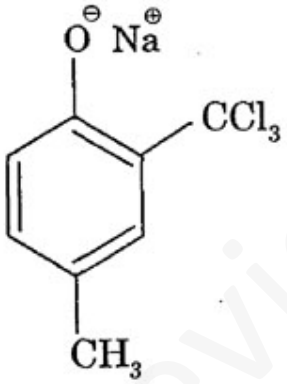

(D)
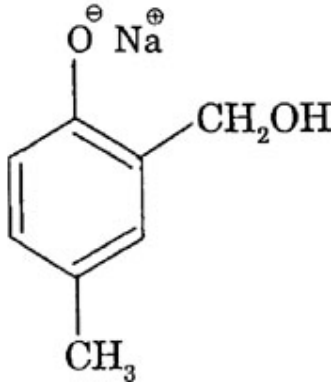

Answer ○ ● ○ ○
(A) (B) (C) (D)

Educational Material Downloaded from http://www.evidyarthi.in/
Get CBSE Notes, Video Tutorials, Test Papers & Sample Papers

eVidyarthi
FREE Education

42. Match the reactions in **Column I** with nature of the reactions/type of the products in **Column II**. Indicate your answer by darkening the appropriate bubbles of the 4×4 matrix given in the ORS.

Column I	Column II
(A) $O_2^- \rightarrow O_2 + O_2^{2-}$	(p) redox reaction
(B) $CrO_4^{2-} + H^+ \rightarrow$	(q) one of the products has trigonal planar structure
(C) $MnO_4^- + NO_2^- + H^+ \rightarrow$	(r) dimeric bridged tetrahedral metal ion
(D) $NO_3^- + H_2SO_4 + Fe^{2+} \rightarrow$	(s) disproportionation

Answer

	p	q	r	s
A	●	○	○	●
B	○	○	●	○
C	●	●	○	○
D	●	○	○	○

43. Match the compounds/ions in **Column I** with their properties/reactions in **Column II**. Indicate your answer by darkening the appropriate bubbles of the 4×4 matrix given in the ORS.

Column I	Column II
(A) C_6H_5CHO	(p) gives precipitate with 2,4-dinitrophenylhydrazine
(B) $CH_3C \equiv CH$	(q) gives precipitate with $AgNO_3$
(C) CN^-	(r) is a nucleophile
(D) I^-	(s) is involved in cyanohydrin formation

Answer

	p	q	r	s
A	●	○	○	●
B	○	●	○	○
C	○	●	●	●
D	○	●	●	○

Educational Material Downloaded from http://www.evidyarthi.in/
Get CBSE Notes, Video Tutorials, Test Papers & Sample Papers

eVidyarthi

44. Match the crystal system/unit cells mentioned in **Column I** with their characteristic features mentioned in **Column II**. Indicate your answer by darkening the appropriate bubbles of the 4×4 matrix given in the ORS.

Column I	**Column II**
(A) simple cubic and face-centred cubic	(p) have these cell parameters $a = b = c$ and $\alpha = \beta = \gamma$
(B) cubic and rhombohedral	(q) are two crystal systems
(C) cubic and tetragonal	(r) have only two crystallographic angles of $90°$
(D) hexagonal and monoclinic	(s) belong to same crystal system

Answer

	p	q	r	s
A	●	○	○	●
B	●	●	○	○
C	○	●	○	○
D	○	●	●	○

45. Let $O(0, 0)$, $P(3, 4)$, $Q(6, 0)$ be the vertices of the triangle OPQ. The point R inside the triangle OPQ is such that the triangles OPR, PQR, OQR are of equal area. The coordinates of R are

(A) $\left(\frac{4}{3}, 3\right)$

(B) $\left(3, \frac{2}{3}\right)$

(C) $\left(3, \frac{4}{3}\right)$

(D) $\left(\frac{4}{3}, \frac{2}{3}\right)$

Answer

(A)	(B)	(C)	(D)
○	○	●	○

Educational Material Downloaded from http://www.evidyarthi.in/
Get CBSE Notes, Video Tutorials, Test Papers & Sample Papers

eVidyarthi
FREE Education

46. If $|z| = 1$ and $z \neq \pm 1$, then all the values of $\frac{z}{1-z^2}$ lie on

(A) a line not passing through the origin

(B) $|z| = \sqrt{2}$

(C) the x-axis

(D) the y-axis

Answer ○ (A) ○ (B) ○ (C) ● (D)

47. Let E^c denote the complement of an event E. Let E, F, G be pairwise independent events with $P(G) > 0$ and $P(E \cap F \cap G) = 0$. Then $P(E^c \cap F^c \mid G)$ equals

(A) $P(E^c) + P(F^c)$

(B) $P(E^c) - P(F^c)$

(C) $P(E^c) - P(F)$

(D) $P(E) - P(F^c)$

Answer ○ (A) ○ (B) ● (C) ○ (D)

48. $\frac{d^2x}{dy^2}$ equals

(A) $\left(\frac{d^2y}{dx^2}\right)^{-1}$

(B) $-\left(\frac{d^2y}{dx^2}\right)^{-1}\left(\frac{dy}{dx}\right)^{-3}$

(C) $\left(\frac{d^2y}{dx^2}\right)\left(\frac{dy}{dx}\right)^{-2}$

(D) $-\left(\frac{d^2y}{dx^2}\right)\left(\frac{dy}{dx}\right)^{-3}$

Answer ○ (A) ○ (B) ○ (C) ● (D)

Educational Material Downloaded from http://www.evidyarthi.in/
Get CBSE Notes, Video Tutorials, Test Papers & Sample Papers

eVidyarthi
FREE Education

49. The differential equation $\frac{dy}{dx} = \frac{\sqrt{1-y^2}}{y}$ determines a family of circles with

(A) variable radii and a fixed centre at $(0, 1)$

(B) variable radii and a fixed centre at $(0, -1)$

(C) fixed radius 1 and variable centres along the x-axis

(D) fixed radius 1 and variable centres along the y-axis

Answer ○ (A) ○ (B) ● (C) ○ (D)

50. Let $\vec{a}, \vec{b}, \vec{c}$ be unit vectors such that $\vec{a} + \vec{b} + \vec{c} = \vec{0}$. Which one of the following is correct?

(A) $\vec{a} \times \vec{b} = \vec{b} \times \vec{c} = \vec{c} \times \vec{a} = \vec{0}$

(B) $\vec{a} \times \vec{b} = \vec{b} \times \vec{c} = \vec{c} \times \vec{a} \neq \vec{0}$

(C) $\vec{a} \times \vec{b} = \vec{b} \times \vec{c} = \vec{a} \times \vec{c} \neq \vec{0}$

(D) $\vec{a} \times \vec{b}, \vec{b} \times \vec{c}, \vec{c} \times \vec{a}$ are mutually perpendicular

Answer ○ (A) ● (B) ○ (C) ○ (D)

51. Let $ABCD$ be a quadrilateral with area 18, with side AB parallel to the side CD and $AB = 2\,CD$. Let AD be perpendicular to AB and CD. If a circle is drawn inside the quadrilateral $ABCD$ touching all the sides, then its radius is

(A) 3 (B) 2 (C) $\frac{3}{2}$ (D) 1

Answer ○ (A) ● (B) ○ (C) ○ (D)

Educational Material Downloaded from http://www.evidyarthi.in/
Get CBSE Notes, Video Tutorials, Test Papers & Sample Papers

eVidyarthi

52. Let $f(x)=\dfrac{x}{\left(1+x^n\right)^{1/n}}$ for $n \geq 2$ and $g(x)=\underbrace{(f \circ f \circ \cdots \circ f)}_{f \text{ occurs } n \text{ times}}(x)$. Then $\int x^{n-2} g(x)\, dx$ equals

(A) $\dfrac{1}{n(n-1)}\left(1+nx^n\right)^{1-\frac{1}{n}}+K$

(B) $\dfrac{1}{n-1}\left(1+nx^n\right)^{1-\frac{1}{n}}+K$

(C) $\dfrac{1}{n(n+1)}\left(1+nx^n\right)^{1+\frac{1}{n}}+K$

(D) $\dfrac{1}{n+1}\left(1+nx^n\right)^{1+\frac{1}{n}}+K$

Answer ● ○ ○ ○

(A) (B) (C) (D)

53. The letters of the word **COCHIN** are permuted and all the permutations are arranged in an alphabetical order as in an English dictionary. The number of words that appear before the word **COCHIN** is

(A) 360 (B) 192 (C) 96 (D) 48

Answer ○ ○ ● ○

(A) (B) (C) (D)

54. Consider the planes $3x-6y-2z=15$ and $2x+y-2z=5$.

STATEMENT-1 : The parametric equations of the line of intersection of the given planes are $x=3+14t,\ y=1+2t,\ z=15t$.

because

STATEMENT-2 : The vector $14\hat{i}+2\hat{j}+15\hat{k}$ is parallel to the line of intersection of given planes.

(A) Statement-1 is True, Statement-2 is True; Statement-2 **is** a correct explanation for Statement-1

(B) Statement-1 is True, Statement-2 is True; Statement-2 **is NOT** a correct explanation for Statement-1

(C) Statement-1 is True, Statement-2 is False

(D) Statement-1 is False, Statement-2 is True

Answer ○ ○ ○ ●

(A) (B) (C) (D)

Educational Material Downloaded from http://www.evidyarthi.in/
Get CBSE Notes, Video Tutorials, Test Papers & Sample Papers

eVidyarthi
FREE Education

55. STATEMENT-1 : The curve $y = \frac{-x^2}{2} + x + 1$ is symmetric with respect to the line $x = 1$.

because

STATEMENT-2 : A parabola is symmetric about its axis.

(A) Statement-1 is True, Statement-2 is True; Statement-2 **is** a correct explanation for Statement-1

(B) Statement-1 is True, Statement-2 is True; Statement-2 **is NOT** a correct explanation for Statement-1

(C) Statement-1 is True, Statement-2 is False

(D) Statement-1 is False, Statement-2 is True

Answer ● ○ ○ ○

(A) (B) (C) (D)

56. Let $f(x) = 2 + \cos x$ for all real x.

STATEMENT-1 : For each real t, there exists a point c in $[t, t+\pi]$ such that $f'(c) = 0$.

because

STATEMENT-2 : $f(t) = f(t + 2\pi)$ for each real t.

(A) Statement-1 is True, Statement-2 is True; Statement-2 **is** a correct explanation for Statement-1

(B) Statement-1 is True, Statement-2 is True; Statement-2 **is NOT** a correct explanation for Statement-1

(C) Statement-1 is True, Statement-2 is False

(D) Statement-1 is False, Statement-2 is True

Answer ○ ● ○ ○

(A) (B) (C) (D)

Educational Material Downloaded from http://www.evidyarthi.in/
Get CBSE Notes, Video Tutorials, Test Papers & Sample Papers

eVidyarthi

57. Lines $L_1 : y - x = 0$ and $L_2 : 2x + y = 0$ intersect the line $L_3 : y + 2 = 0$ at P and Q, respectively. The bisector of the acute angle between L_1 and L_2 intersects L_3 at R.

STATEMENT-1 : The ratio $PR : RQ$ equals $2\sqrt{2} : \sqrt{5}$.

because

STATEMENT-2 : In any triangle, bisector of an angle divides the triangle into two similar triangles.

(A) Statement-1 is True, Statement-2 is True; Statement-2 **is** a correct explanation for Statement-1

(B) Statement-1 is True, Statement-2 is True; Statement-2 **is NOT** a correct explanation for Statement-1

(C) Statement-1 is True, Statement-2 is False

(D) Statement-1 is False, Statement-2 is True

Answer ○ (A) ○ (B) ● (C) ○ (D)

58. Which one of the following statements is correct?

(A) $G_1 > G_2 > G_3 > \cdots$

(B) $G_1 < G_2 < G_3 < \cdots$

(C) $G_1 = G_2 = G_3 = \cdots$

(D) $G_1 < G_3 < G_5 < \cdots$ and $G_2 > G_4 > G_6 > \cdots$

Answer ○ (A) ○ (B) ● (C) ○ (D)

59. Which one of the following statements is correct?

(A) $A_1 > A_2 > A_3 > \cdots$

(B) $A_1 < A_2 < A_3 < \cdots$

(C) $A_1 > A_3 > A_5 > \cdots$ and $A_2 < A_4 < A_6 < \cdots$

(D) $A_1 < A_3 < A_5 < \cdots$ and $A_2 > A_4 > A_6 > \cdots$

Answer ● (A) ○ (B) ○ (C) ○ (D)

Educational Material Downloaded from http://www.evidyarthi.in/
Get CBSE Notes, Video Tutorials, Test Papers & Sample Papers

eVidyarthi

60. Which one of the following statements is correct?
(A) $H_1 > H_2 > H_3 > \cdots$
(B) $H_1 < H_2 < H_3 < \cdots$
(C) $H_1 > H_3 > H_5 > \cdots$ and $H_2 < H_4 < H_6 < \cdots$
(D) $H_1 < H_3 < H_5 < \cdots$ and $H_2 > H_4 > H_6 > \cdots$

M61-63 : Paragraph for Question Nos. 61 to 63

If a continuous function f defined on the real line **R**, assumes positive and negative values in **R** then the equation $f(x) = 0$ has a root in **R**. For example, if it is known that a continuous function f on **R** is positive at some point and its minimum value is negative then the equation $f(x) = 0$ has a root in **R**.

Consider $f(x) = ke^x - x$ for all real x where k is a real constant.

Answer ○ ● ○ ○
(A) (B) (C) (D)

61. The line $y = x$ meets $y = ke^x$ for $k \le 0$ at
(A) no point
(B) one point
(C) two points
(D) more than two points

Answer ○ ● ○ ○
(A) (B) (C) (D)

62. The positive value of k for which $ke^x - x = 0$ has only one root is
(A) $\frac{1}{e}$
(B) 1
(C) e
(D) $\log_e 2$

Answer ● ○ ○ ○
(A) (B) (C) (D)

63. For $k > 0$, the set of all values of k for which $ke^x - x = 0$ has two distinct roots is
(A) $\left(0, \frac{1}{e}\right)$
(B) $\left(\frac{1}{e}, 1\right)$
(C) $\left(\frac{1}{e}, \infty\right)$
(D) $(0, 1)$

Answer ● ○ ○ ○
(A) (B) (C) (D)

Educational Material Downloaded from http://www.evidyarthi.in/
Get CBSE Notes, Video Tutorials, Test Papers & Sample Papers

eVidyarthi
FREE Education

64. Let $f(x)=\dfrac{x^2-6x+5}{x^2-5x+6}$.

Match the expressions/statements in **Column I** with expressions/statements in **Column II** and indicate your answer by darkening the appropriate bubbles in the 4×4 matrix given in the ORS.

Column I	**Column II**
(A) If $-1<x<1$, then $f(x)$ satisfies	(p) $0<f(x)<1$
(B) If $1<x<2$, then $f(x)$ satisfies	(q) $f(x)<0$
(C) If $3<x<5$, then $f(x)$ satisfies	(r) $f(x)>0$
(D) If $x>5$, then $f(x)$ satisfies	(s) $f(x)<1$

Answer

	p	q	r	s
A	●	○	●	●
B	○	●	○	●
C	○	●	○	●
D	●	○	●	●

Educational Material Downloaded from http://www.evidyarthi.in/
Get CBSE Notes, Video Tutorials, Test Papers & Sample Papers

eVidyarthi

65. Let (x, y) be such that

$$\sin^{-1}(ax) + \cos^{-1}(y) + \cos^{-1}(bxy) = \frac{\pi}{2}.$$

Match the statements in **Column I** with statements in **Column II** and indicate your answer by darkening the appropriate bubbles in the 4×4 matrix given in the ORS.

Column I	**Column II**
(A) If $a = 1$ and $b = 0$, then (x, y)	(p) lies on the circle $x^2 + y^2 = 1$
(B) If $a = 1$ and $b = 1$, then (x, y)	(q) lies on $(x^2 - 1)(y^2 - 1) = 0$
(C) If $a = 1$ and $b = 2$, then (x, y)	(r) lies on $y = x$
(D) If $a = 2$ and $b = 2$, then (x, y)	(s) lies on $(4x^2 - 1)(y^2 - 1) = 0$

Answer

	p	q	r	s
A	●	○	○	○
B	○	●	○	○
C	●	○	○	○
D	○	○	○	●

Educational Material Downloaded from http://www.evidyarthi.in/
Get CBSE Notes, Video Tutorials, Test Papers & Sample Papers

eVidyarthi

66. Match the statements in **Column I** with the properties in **Column II** and indicate your answer by darkening the appropriate bubbles in the 4 × 4 matrix given in the ORS.

Column I	**Column II**
(A) Two intersecting circles	(p) have a common tangent
(B) Two mutually external circles	(q) have a common normal
(C) Two circles, one strictly inside the other	(r) do not have a common tangent
(D) Two branches of a hyperbola	(s) do not have a common normal

Answer

	p	q	r	s
A	●	●	○	○
B	●	●	○	○
C	○	●	●	○
D	○	●	●	○

Educational Material Downloaded from http://www.evidyarthi.in/
Get CBSE Notes, Video Tutorials, Test Papers & Sample Papers