11 Light: Shadows and Reflections

In the Western Ghat region of Maharashtra, Keshav spends part of his summer vacation at his friend Jatin's grandparents' village. Having lived in a big city, he finds the forests, fresh air, sounds of gushing streams, and chirping birds a novel experience.

However, for Keshav, the most fascinating sight is the dance of hundreds of fireflies at night, flashing their lights in a wonderful performance. Jatin's grandparents explain that fireflies are seasonal insects and they use light to communicate. Unfortunately, Keshav also learns the number of fireflies is decreasing due to light pollution, reduced forest cover, and excessive tourism.

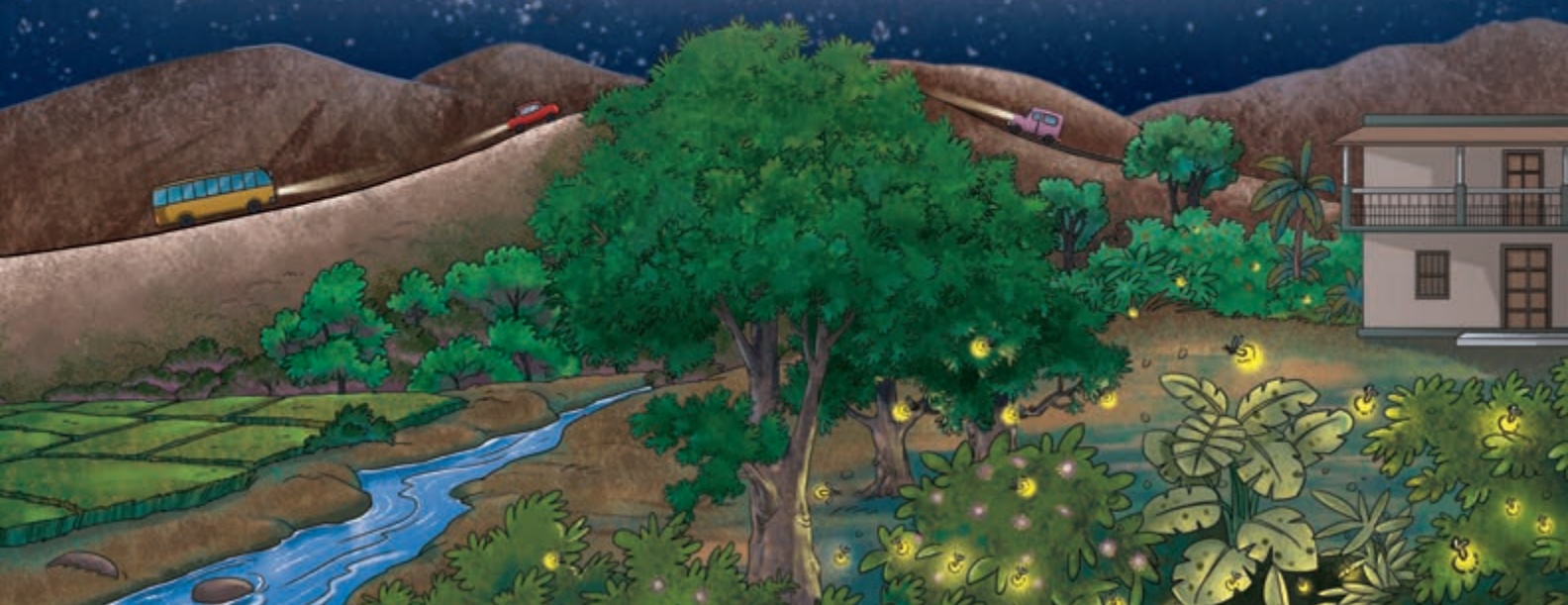

At the end of their vacation, Keshav and Jatin board an evening bus back to their city. As the bus winds through the hilly roads, Keshav watches the moonlit landscape and the beams from the headlights of passing vehicles flashing by. He is reminded of the many poems and songs about moonlight, and wonders—does the Moon actually produce its own light? Did we not learn in the chapter 'Beyond Earth' in the Grade 6 Science textbook *Curiosity* that all other objects in our solar system shine only by reflecting the light of the Sun? Is moonlight just reflected sunlight? Which objects give off their own light? While thinking, he notices something strange— light seems to move in a straight line!

© NCERT not to be republished

11.1 Sources of Light

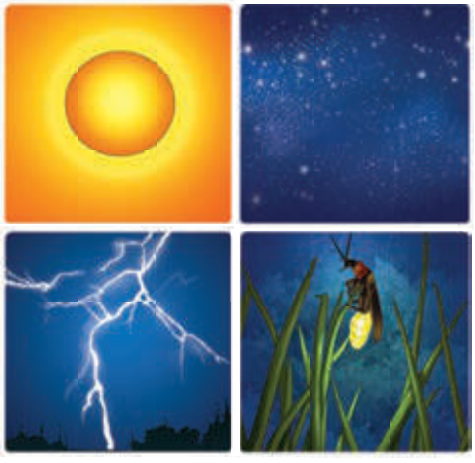

Fig. 11.1: Some natural sources of light

The Sun gives out or emits its own light and is the main source of natural light on the Earth. Stars, lightning, natural fire, and certain animals also emit their own light (Fig. 11.1).

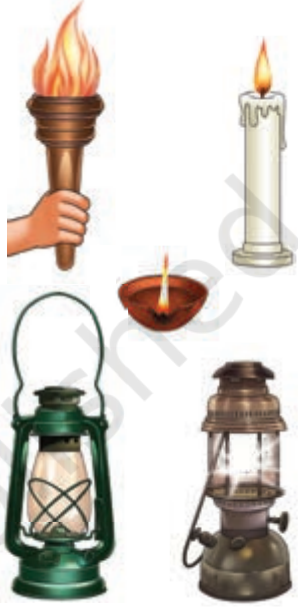

Fig. 11.2: Fire as a source of artificial light

In ancient times, humans learnt to create fire— the earliest form of artificial lighting. With time, they learnt to create fire using different fuels, such as animal fat, oil, wax, and gas (Fig. 11.2).

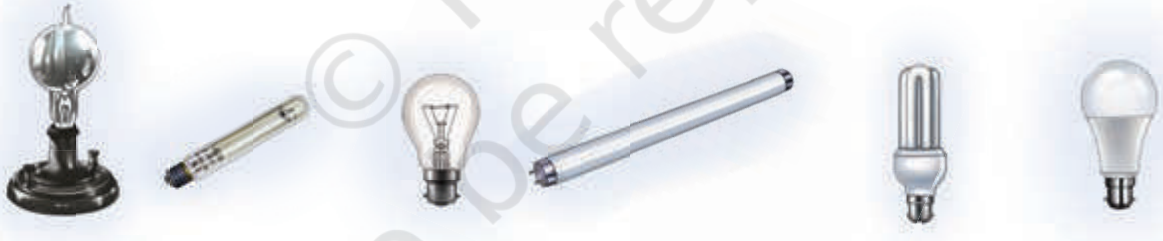

Fig. 11.3: Some sources of electric light

With the invention of electricity and different kinds of electric light sources, most of the lighting needs of humans are now met by electric lighting (Fig. 11.3).

Objects that emit their own light are called **luminous** objects. Objects that do not emit their own light are called **non-luminous** objects. The Moon is a non-luminous object. It does not emit its own light. It just reflects the light emitted by the Sun that falls on it.

Science and Society

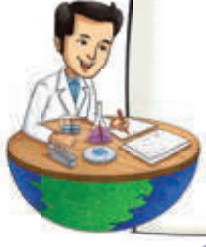

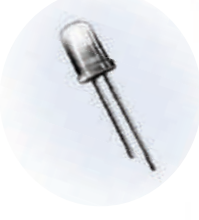

Light Emitting Diode (LED) lamps are modern light sources that consume much less power, are brighter and last longer than traditional lamps. This not only reduces electricity bills but is also better for environment. Recognising their advantages, the Indian government has made substantial efforts to promote the use of LED lamps nationwide. At their end of life, LED lamps must be appropriately disposed or recycled, and not thrown in the garbage.

© NCERT not to be republished

11.2 Does Light Travel in a Straight Line?

Let us do an activity to try to find out.

Activity 11.1:

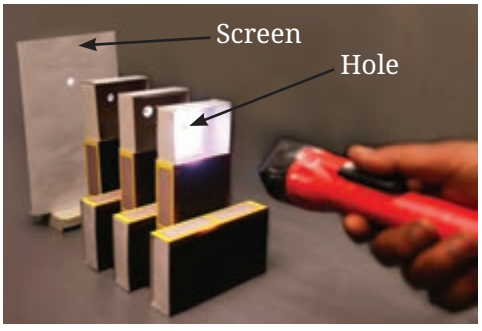

Fig. 11.4: Matchbox activity—light through holes

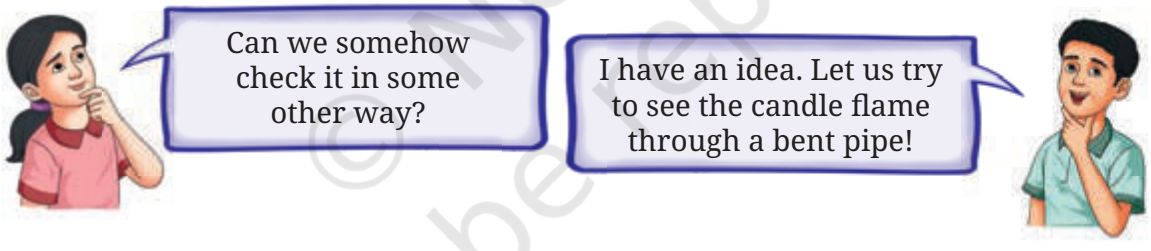

Let us investigate

- Take three matchboxes and make a hole in the inner tray of each matchbox, exactly at the same position.
- Arrange these three matchboxes in a straight line. Make sure that all three holes are exactly at the same height and are in a line as shown in Fig. 11.4.
- Place a torch light on one side of the matchboxes, ensuring that its lamp is at the height of the holes.
- Place a cardboard (screen) on the other side of the matchboxes and obtain a bright spot on it. (You may need to slightly adjust the heights of boxes.)
- Move one of the matchboxes slightly to a side or up and down. Are you able to obtain the light spot on the screen now?

When all the three holes are not in the same line, we could not obtain the light spot on the screen. These observations suggest that light travels in a straight line.

Should we also try out this idea?

Activity 11.2: Let us explore

Caution—Use a lighted candle under adult supervision only.

- Take a long hollow pipe of some flexible material and align it so that you can see the candle flame as shown in Fig. 11.5a.
- Now, bend the pipe and try to see the candle flame again (Fig. 11.5b). Can you still see it?

You could see the candle flame through a straight pipe but not through a bent pipe. This shows that light travels in a straight line.

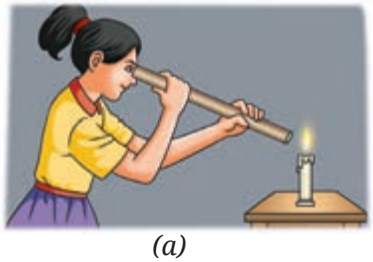

(a)

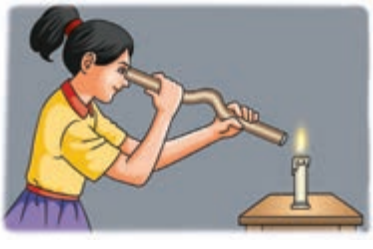

(b)

Fig. 11.5: Viewing candle flame through (a) a straight pipe (b) a bent pipe

© NCERT not to be republished

Caution—Use a laser only under teachers' supervision. Avoid using high-power lasers for this activity; a low-power laser pointer is sufficient. Never point the laser beam directly at anyone's eyes, as it can cause serious eye damage.

DIVE DEEPER

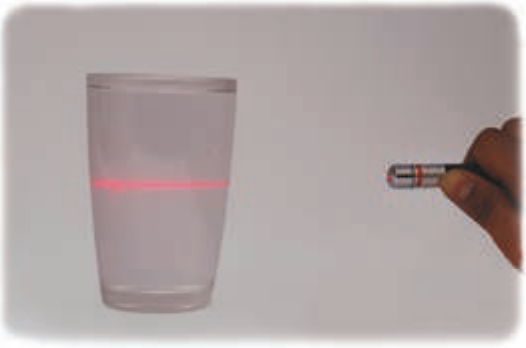

Pass a laser beam through a beaker filled with water in which a drop of milk is added to make the laser beam easily visible. What do you observe? Do you see that the beam of laser light inside water follows a straight path?

However, light can sometimes even bend around corners! This is something you will learn in the higher grades.

11.3 Light through Transparent, Translucent, and Opaque Materials

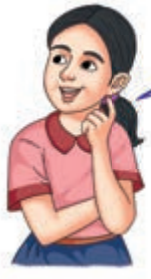

What happens when an object comes in the path of light?

Let us place objects made of different materials in the path of light and find out.

Activity 11.3: Let us experiment

- Collect objects made of different materials. Also, you will need a torch.

Table 11.1: Light through different materials

Material	Transparent/ Translucent/ Opaque	Light will pass fully/partially/not at all	
		My prediction	My observation
Cardboard			
Paper			
Glass			
Tracing paper			
Thick cloth			
...			
...			

© NCERT not to be republished

- List the materials of the objects in Table 11.1 and **classify** them into transparent, translucent, and opaque (In the chapter 'Materials Around Us' in the Grade 6 Science textbook *Curiosity* you learnt to classify materials into transparent, translucent, and opaque, depending on how you could see through them).

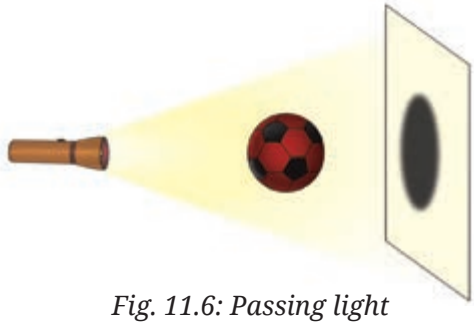

Fig. 11.6: Passing light through different materials

- Go to a dark room, turn on the torch, and place it at such a position that you get a spot of light from the torch on a wall. Or you may place a cardboard screen as shown in Fig. 11.6 and get the spot of light on it.
- We will now conduct this activity in two parts—prediction and observation.
  - **Predict** what will happen if you hold an object in front of the light coming out of the torch. Would you continue to see the spot of light on the screen? Note your prediction in Table 11.1.
  - Now, actually place the object between the torch and the screen. Does light pass through the object? Note your observation in Table 11.1.
- Repeat this for all the objects.

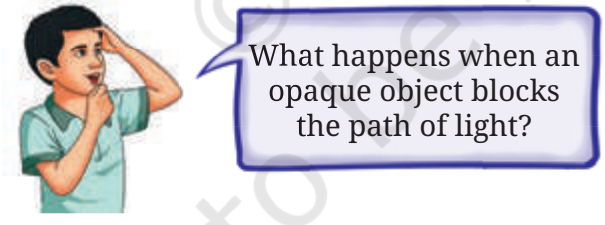

Was your observation the same as your prediction? What conclusions could you draw? Light passes almost completely through **transparent** materials. Light passes partially through **translucent** materials. Light does not pass through **opaque** materials.

11.4 Shadow Formation

What did you see on the screen in Activity 11.3 when an opaque object was placed in the path of light? Did you see a dark patch on the wall? Why was this dark patch formed?

We now know that light travels in a straight line. So, when an opaque object is placed in its path, light is blocked. The dark patch, where light does not reach, is the **shadow**.

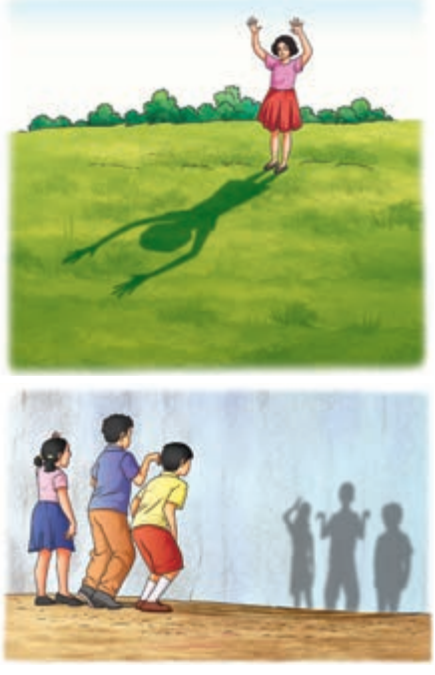

Fig. 11.7: Shadows around us

© NCERT not to be republished

We have noticed shadows of ourselves and other objects around us when we are in the Sun or under a light (Fig. 11.7). Also, you might have had fun making different shapes with shadows sometime.

Do translucent and transparent objects create shadows or not? Did you **notice** that in Activity 11.3? Opaque objects form darker shadows. Translucent objects make lighter shadows. Even some transparent objects can create faint shadows!

Let us learn more about shadows.

Activity 11.4: Let us explore

- Collect some opaque objects of different shapes and sizes.
- Repeat Activity 11.3, but this time, carry out the actions mentioned in the first column of Table 11.2.
- **Observe** the shape and size of the shadow on the screen for each of the actions.

Did the shadow form in all cases? Was the shape and size of the shadow the same as the object?

- **Record** your observations in the second column of Table 11.2.

Table 11.2: Observation of shadows

Action	Observations regarding shadow
The screen is removed.	
The object is removed.	
The torch is switched off.	
The object is moved closer to the screen, keeping the torch and the screen fixed.	
The object is moved closer to the torch, keeping the torch and the screen fixed.	
The object is tilted, keeping the torch and the screen fixed.	
The colour of the object is changed.	

What **conclusions** do you draw from this activity? What do we need to observe a shadow? Does the colour of the shadow change when the colour of the object is changed?

Shadows are formed when an object blocks light from falling on a screen. We need a source of light, an opaque object, and a screen

© NCERT not to be republished

to observe a shadow. The walls, floor, ground, or any other surface acts as a screen for observing shadows in our daily life.

The shape, size, and sharpness of the shadow depend on the position of the object relative to the light source and the screen. The shadows may give information about the object or we may not be able to guess the object at all. Changing the colour of opaque objects does not change the colour of the shadows.

Fascinating Facts

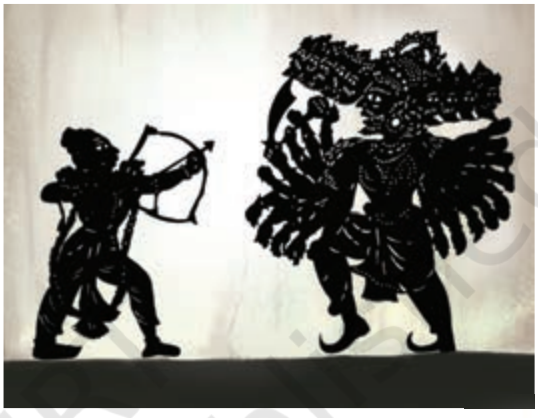

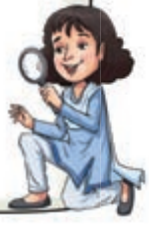

Shadow play, or shadow puppetry, has been a part of our cultural heritage for centuries. In this art form, flat cut-out figures called shadow puppets are placed between a light source and a screen. By moving the puppets and the light, puppeteers can create life-like movements, bringing the characters to life. Different regions have their own unique styles, like the *Charma Bahuli Natya* in Maharashtra, *Keelu Bomme* and *Tholu Bommalata* of Andhra Pradesh, *Togalu Gombeyaata* in Karnataka, *Ravana Chhaya* in Odisha, *Tholpavakoothu* in Kerala, and *Bommalattam* in Tamil Nadu. These are used not only for entertainment but also communicate important messages to the community.

11.5 Reflection of Light

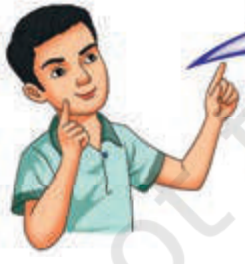

When the opaque object was a shiny object like a polished steel plate, I got a shadow on the screen, but I also saw that there was a bright spot of light on the wall on the opposite side. Why was it so?

Activity 11.5: Let us investigate

- Find a shiny flat steel plate or a plane mirror, that is, a mirror that is flat and not curved.
- Take it outside and let the sunlight fall on the shiny surface. What can you do to redirect light on the wall on which the sunlight is not falling directly?

© NCERT not to be republished

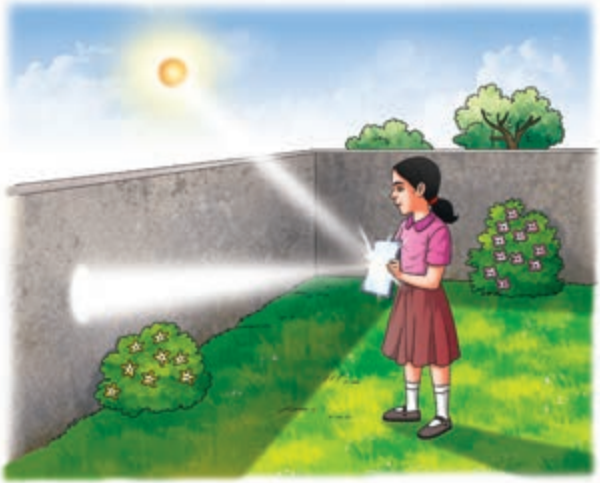

Fig. 11.8: Using mirror to redirect sunlight on a wall

- Turn the shiny plate or mirror in different directions to redirect the light onto a wall or a nearby surface (Fig. 11.8). Do you see a spot of light on the wall? Does it mean that the shiny plate or mirror has changed the direction of light?
- Now, tilt the shiny plate or mirror in different ways and observe the light spot on the wall. Does it change position? Notice how light always travels in straight lines and changes direction when it falls on the shiny plate or mirror.

What conclusion do you draw from your observations? This activity suggests that a shiny surface or a mirror changes the direction of light that falls upon it. This change in direction of light by a mirror is called the **reflection of light**. Let us try to understand the reflection of light by a mirror.

Activity 11.6: Let us experiment

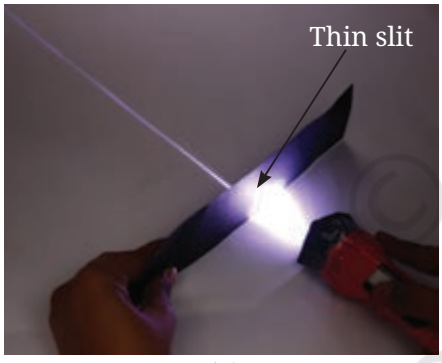

(a)

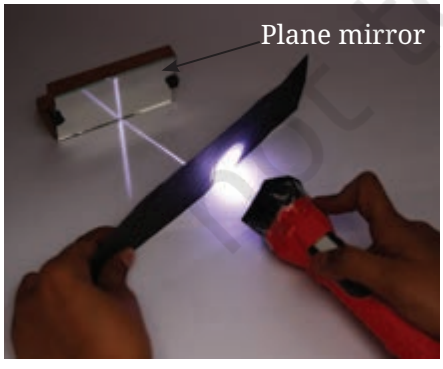

(b)

Fig. 11.9: (a) A light beam (b) Reflection of light in a plane mirror

- Take a plane mirror with stand, a torch, a comb, a sheet of white paper, and a strip of black paper.
- Using the black paper, close all openings of the comb, except for one to make a thin slit.
- Spread a white paper on a table, hold the comb perpendicular to the sheet of paper and shine the torch light on the slit. Adjust the comb and torch slightly till you see a thin beam of light along the paper which has passed through the slit (Fig. 11.9a).
- Now, place the mirror in the path of the light beam while keeping the comb steady (Fig. 11.9b). What do you observe?

The path of the light beam is changed after falling on the mirror. The reflection of light occurs at the mirror.

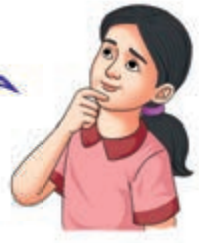

In a mirror, I can also see my face. Is that also due to the reflection of light?

© NCERT not to be republished

11.6 Images Formed in a Plane Mirror

Look into the mirror. Do you see your face in it? What you see is a reflection of your face in the mirror. We also see reflections of other objects that are in front of the mirror. Let us try to find out more about this.

Activity 11.7: Let us experiment

- Take a plane mirror and a pen or some other object.

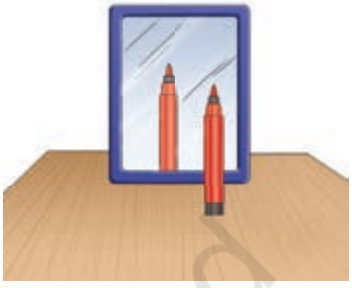

Fig. 11.10: Image of a pen in a plane mirror

- Place the pen in front of the mirror as shown in Fig. 11.10.

What do you see in the mirror? It appears as if a similar pen is placed behind the mirror. The pen which appears behind the mirror is the **image** of the pen formed by the mirror. The pen itself is the **object**.

- Now, move the pen to different positions in front of the mirror and **compare** the sizes of the images of the pen at each position.

Are the two sizes the same? The image formed by a plane mirror is of the same size as the object.

- Again, move the pen to different positions in front of the mirror and observe if the image is upright at each position.

Does the tip of the pen appear on top at each position? An upright image is called **erect**. An image formed by a plane mirror is erect.

- Now, place a screen vertically behind the mirror. Move it around. Do you get the image on the screen? Repeat this by placing the screen in front of the mirror.

The image formed by a plane mirror cannot be obtained on a screen.

Activity 11.8: Let us experiment

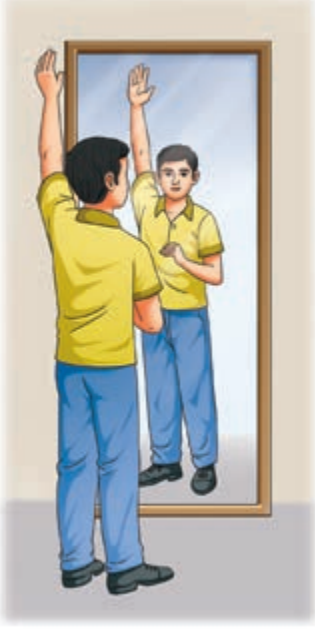

Fig. 11.11: Observing one's own image in a mirror

- Stand in front of a plane mirror and look at your image (Fig. 11.11). Notice how far it appears to be from the mirror.
- Now, stand close to the mirror. Is the image also closer to the mirror?
- Stand at different distances from the mirror and notice how far the image appears to be from the mirror in each case. Do you find any relation between your distance from the mirror and the distance of your image from the mirror?

© NCERT not to be republished

You might have noticed that when you stand close to the plane mirror, the image also appears to be close to the mirror. The image appears to be far from the mirror when you stand far from the plane mirror.

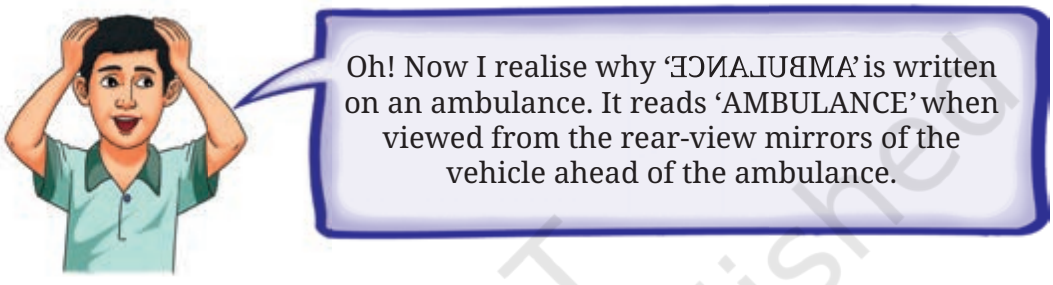

- Raise your left arm. Which arm does your image raise?

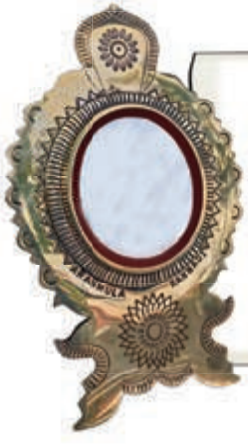

- Touch your right ear. Which ear does your image touch?

You find that your left appears right in your image and your right appears left in your image. This type of perceived left-right reversal is called **lateral inversion**. There is lateral inversion in the images formed by a plane mirror.

FASCINATING FACTS

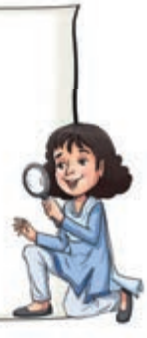

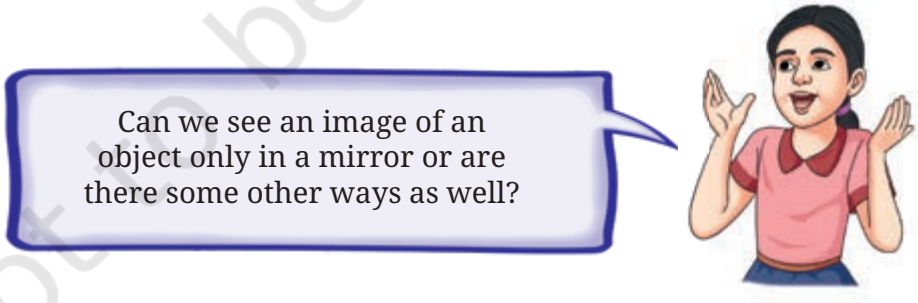

When mirrors were invented is not known. Earlier, mirrors were made by polishing stone or metal. When glass mirrors started being made, the art of making metal mirrors got lost gradually. However, it still survives, for example, in Kerala, where *Aranmula Kannadi*, a unique metal surface mirror has been made for centuries.

11.7 Pinhole Camera

A pinhole camera is a device in which the light rays from an object pass through a tiny hole (a pinhole) and form an image on a screen.

© NCERT not to be republished

Activity 11.9: Let us explore

Caution—Use a lighted candle under adult supervision only.

- Take a piece of cardboard and a candle. Make a small hole in the cardboard.
- In a dimly lit room, position the cardboard at a short distance from a screen.
- Place a lighted candle in front of it as shown in Fig. 11.12a.

What do you see on the screen? Light coming from the flame passes through the hole on the cardboard and forms an image of the candle flame on the screen. Do you notice anything surprising? The image of the candle flame is upside down, that is, inverted.

Let us now make a pinhole camera, which you can use outdoors.

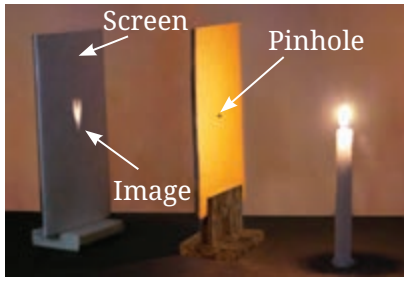

(a)

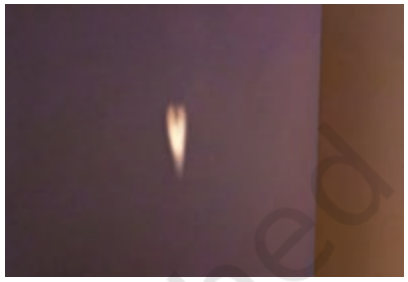

(b)

Fig. 11.12: (a) A simple pinhole camera (b) Image of a candle flame on screen

Activity 11.10: Let us construct

- Take two boxes of cardboard such that one can slide into another with very little gap in between them. Cut open one side of each box.
- On the opposite face of the larger box, make a small hole in the middle (Fig. 11.13a).
- On the opposite face of the smaller box, cut out a square from the middle with a side of about 5–6 cm. Cover this opening with a thin translucent paper (like a tracing paper) to form a screen (Fig. 11.13b).
- Slide the smaller box inside the larger one in such a way that the side with the tracing paper is inside (Fig. 11.13c).

Hold the pinhole camera with the pinhole facing the object and look through the open side of the smaller box. Cover your head and the camera with a dark cloth. Look at a distant object, like a tree or building, in bright sunlight and move the smaller box forward or backward until an image appears on the tracing paper.

Do the images seen in the camera show the colours of the objects on the other side? Are the images erect or upside down?

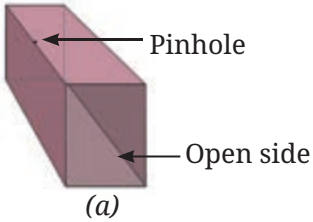

(a)

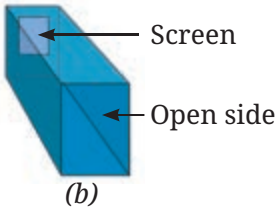

(b)

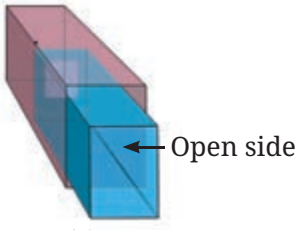

(c)

Fig. 11.13: A sliding pinhole camera

© NCERT not to be republished

DIVE DEEPER

A pinhole camera gives an upside down image. On the other hand, there is lateral inversion in the image formed by a mirror but it is not upside down. We will learn more about this in higher grades.

11.8 Making Some Useful Items

After having learnt that light travels in a straight line and is reflected by mirrors, it is time to **create** some useful items based on this learning.

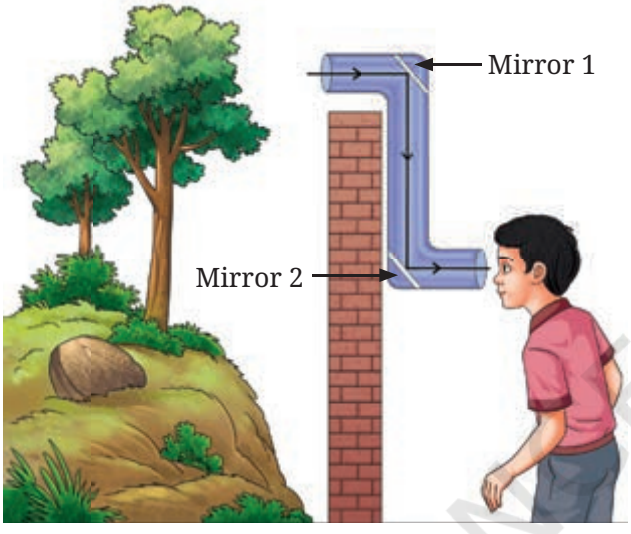

Fig. 11.14: A periscope

11.8.1 Periscope

We can make a simple periscope by placing two plane mirrors in a Z-shaped box as shown in Fig. 11.14.

Reflection from two mirrors enables us to see objects that are not visible directly. Periscopes are used in submarines, tanks, or by soldiers to see outside their bunkers. You may use it to look ahead when standing behind taller friends.

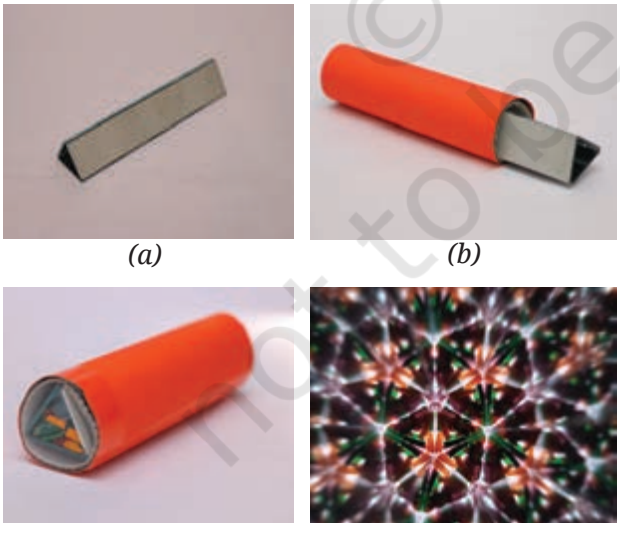

Fig. 11.15: A kaleidoscope

11.8.2 Kaleidoscope

Get three rectangular plane mirror strips of equal width and join them together in a triangular manner as shown in Fig. 11.15a. You may use three strips of thick reflective paper instead of mirrors. Fix these in a circular tube of thick chart paper (Fig. 11.15b). On one end of the tube, fix a transparent plastic sheet using a rubber band or an adhesive tape. Place several broken pieces of coloured bangles or beads on this (Fig. 11.15c), and cover it with a tracing paper using a rubber band or an adhesive tape.

When you peep through the open side, you view a beautiful pattern (Fig. 11.15d). Even if you leave both sides of the kaleidoscope open and

© NCERT not to be republished

point it towards a tree or other objects, you see beautiful patterns. An interesting feature of the kaleidoscope is that one always gets to see a different pattern every time the kaleidoscope is turned about. Since there are 3 mirrors, and multiple images (due to reflections of reflections), many interesting patterns are formed. Designers and artists often use kaleidoscopes to get ideas for new patterns.

In a Nutshell

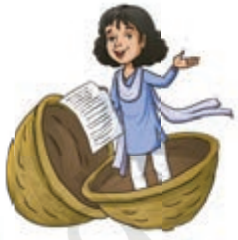

- Objects that emit their own light are called luminous objects.
- Light travels in a straight line.
- Light passes almost completely through transparent materials. Light passes partially through translucent materials. Light does not pass through opaque materials.
- A shadow is formed when light is blocked by an object. Opaque objects form darker shadows. Translucent objects make lighter shadows. Some transparent objects can create faint shadows.
- The change in the direction of light by a mirror is called reflection of light.
- The image formed by a plane mirror is of the same size as the object, is erect, cannot be obtained on a screen, and is laterally inverted.
- A pinhole camera creates an inverted image of an object on a screen.

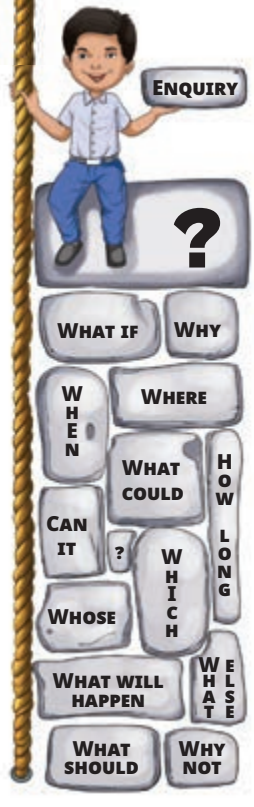

Let Us Enhance Our Learning

1. Which of the following are luminous objects?

   Mars, Moon, Pole Star, Sun, Venus, Mirror
2. Match the items in Column A with those in Column B.

Column A	Column B
Pinhole camera	Blocks light completely
Opaque object	The dark region formed behind the object
Transparent object	Forms an inverted image
Shadow	Light passes almost completely through it

© NCERT not to be republished

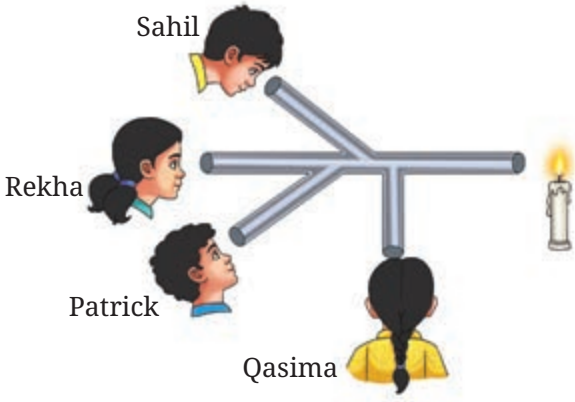

Fig. 11.16

3. Sahil, Rekha, Patrick, and Qasima are trying to observe the candle flame through the pipe as shown in Fig. 11.16. Who can see the flame?
4.

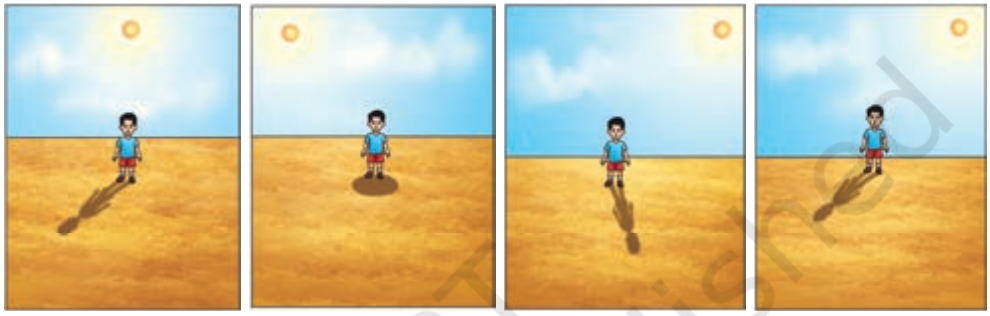

Look at the images shown in Fig. 11.17 and select the correct image showing the shadow formation of the boy.

(a) *(b)* *(c)* *(d)*

Fig. 11.17

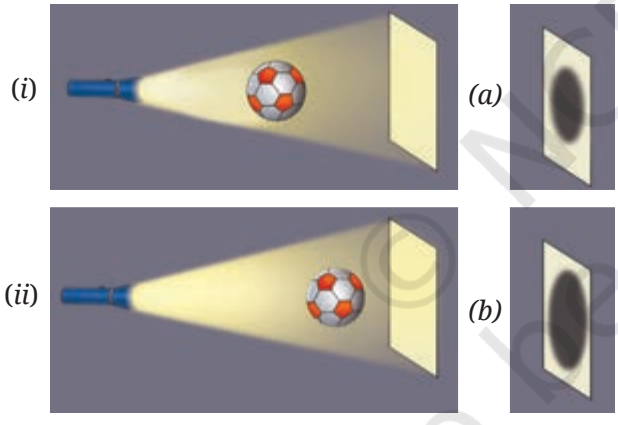

Fig. 11.18

5. The shadow of a ball is formed on a wall by placing the ball in front of a fixed torch as shown in Fig. 11.18. In scenario (i) the ball is closer to the torch, while in scenario (ii) the ball is closer to the wall. Choose the most accurate representation of the shadows formed in both scenarios from the options provided (a and b).
6. Based on Fig. 11.18, match the position of the torch in Column A with the characteristics of the ball's shadow in Column B.

Column A	Column B
If the torch is close to the ball	The shadow would be smaller
If the torch is far away	The shadow would be larger
If the ball is removed from the set-up	Two shadows would appear on the screen
If two torches are present in the set-up on the left side of the ball	A bright spot would appear on the screen

© NCERT not to be republished

7.

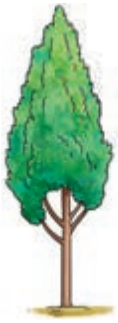

Fig. 11.19

Suppose you view the tree shown in Fig. 11.19 through a pinhole camera. Sketch the outline of the image of the tree formed in the pinhole camera.

8. Write your name on a piece of paper and hold it in front of a plane mirror such that the paper is parallel to the mirror. Sketch the image. What difference do you notice? Explain the reason for the difference.
9. Measure the length of your shadow at 9 AM, 12 PM, and 4 PM with the help of your friend. Write down your observations:
   (i) At which of the given times is your shadow the shortest?
   (ii) Why do you think this happens?
10. On the basis of following statements, choose the correct option.

    Statement A: Image formed by a plane mirror is laterally inverted.

    Statement B: Images of alphabets T and O appear identical to themselves in a plane mirror.

    (i) Both statements are true
    (ii) Both statements are false
    (iii) Statement A is true, but statement B is false
    (iv) Statement A is false, but statement B is true
11.

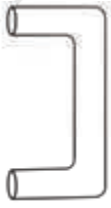

Fig. 11.20

Suppose you are given a tube of the shape shown in the Fig. 11.20 and two plane mirrors smaller than the diameter of the tube. Can this tube be used to make a periscope? If yes, mark where you will fix the plane mirrors.

12.

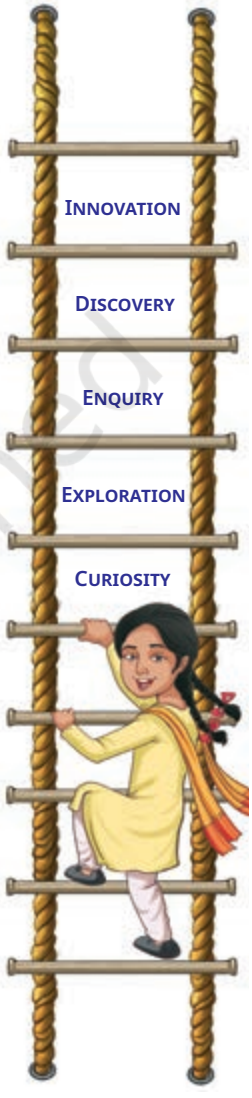

We do not see the shadow on the ground of a bird flying high in the sky. However, the shadow is seen on the ground when the bird swoops near the ground. Think and explain why it is so.

Exploratory Projects

- Have you ever seen a firefly where you live? If no, ask your elders if fireflies were seen earlier in your region. If yes, find out the reasons for their not being seen anymore. Develop a story about it.

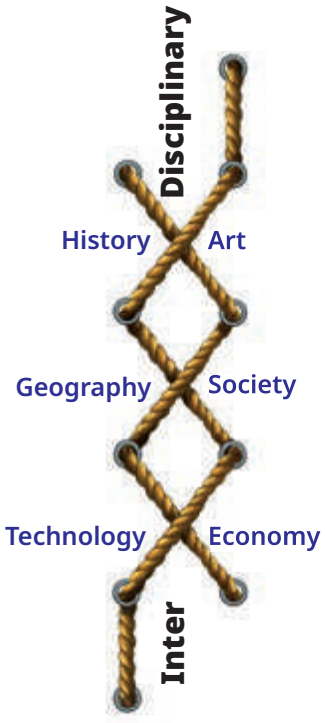

- Repeat Activity 11.4, but this time cover the face of the torch with a coloured transparent paper and observe the colour of

© NCERT not to be republished

the shadow. Repeat this using transparent paper of different colours. Report your conclusions.

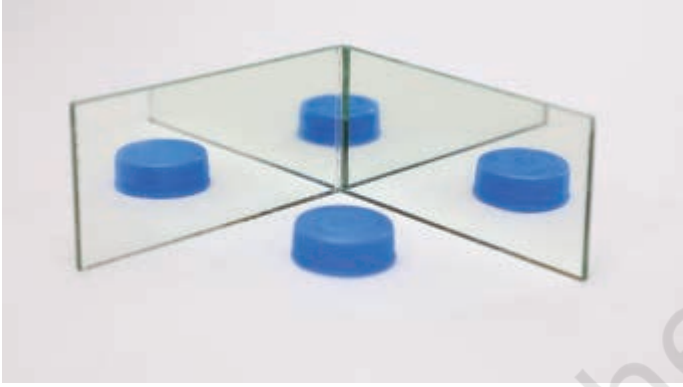

Fig. 11.21: Observing images in two mirrors

- A plane mirror forms only a single image of an object. But what will happen if two or more mirrors are kept at an angle with each other or parallel to each other? Find out by placing two mirrors as shown in Fig. 11.21.

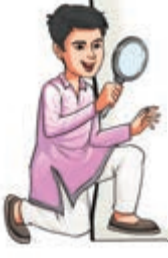

- You are given a small piece of a plane mirror. Can this piece form an image of an object much larger than the mirror, like a large tree? Think and predict. Then carry out the activity.

Fascinating Facts

Light emitted by the Sun takes about 8 minutes and 20 seconds to reach the Earth. Hence, if the Sun were to suddenly stop emitting light, we would not know that for another 8 minutes 20 seconds.

© NCERT not to be republished